ABAKADA

Name: _____

Count the correct number of and tens and ones.

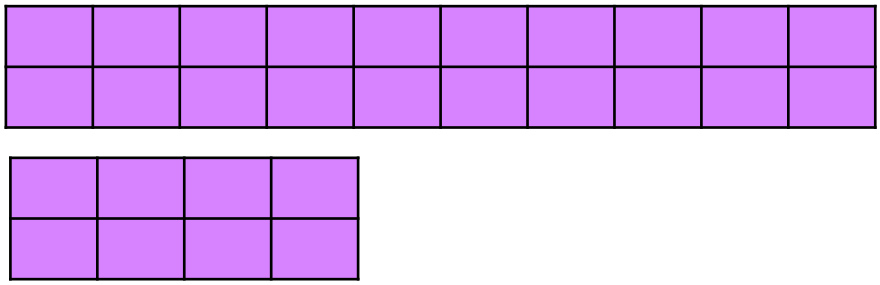

Tens	Ones

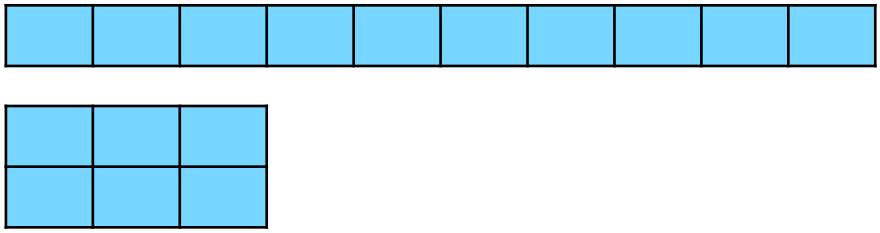

Tens	Ones

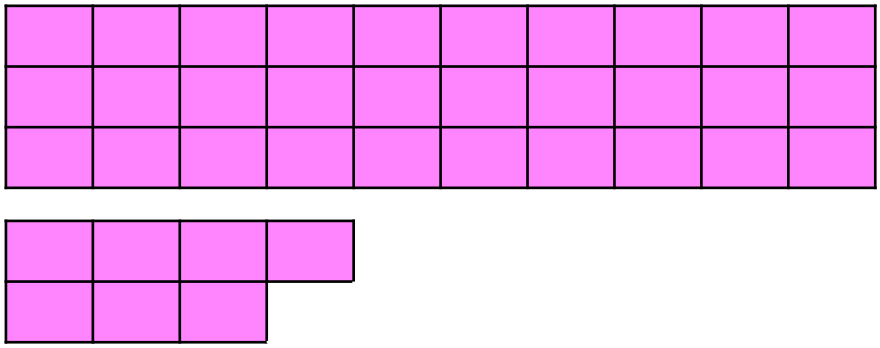

Tens	Ones

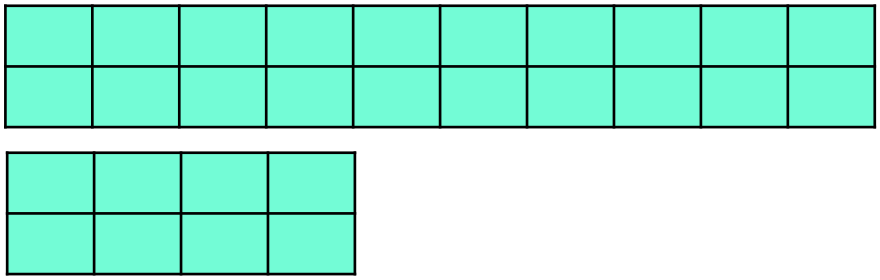

Tens	Ones